Name Key

Organic Chemistry 2220

Eighth Drill Test (Sample)
Answer All Questions

1)

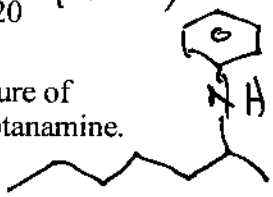

Draw the structure of N-phenyl-2-heptanamine.

2)

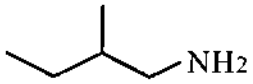

Name the compound shown.

2-methyl-1-butanamine

3) Which of the following is MOST soluble in water?

A. 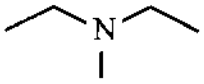

B. 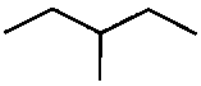

C. 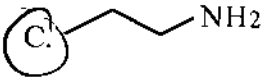

D. 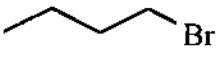

4) Complete the following reactions.

a) 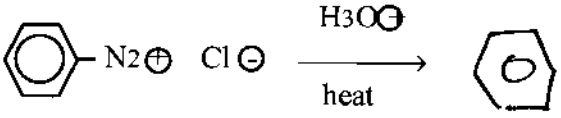

b) 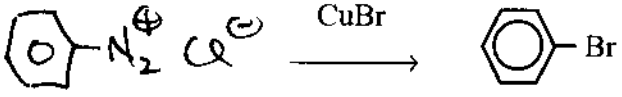

c) $(CH_3)_2CHC{\equiv}N \xrightarrow{LiAlH_4} (CH_3)_2CHCH_2NH_2$

d) $CH_3CH_2N_3 \xrightarrow{LiAlH_4} CH_3CH_2NH_2$

e) 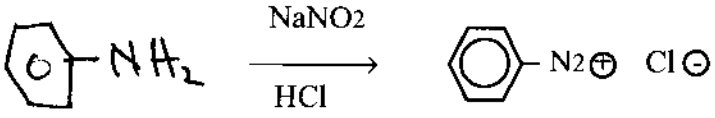

f) $(CH_3)_2CHCH_2Br \xrightarrow{NH_3} (CH_3)_2CHCH_2NH_2$

g) 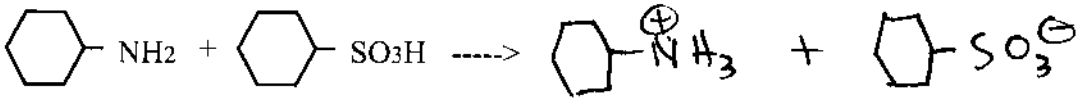

5)

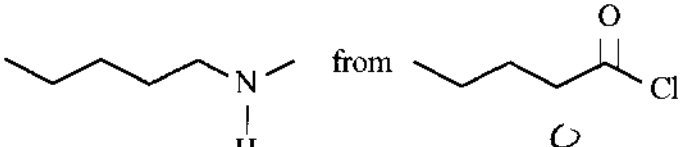

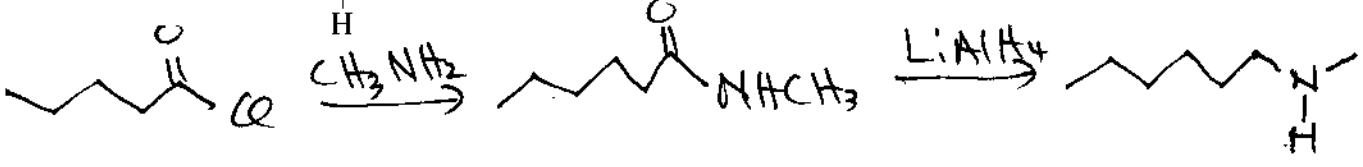

Propose a synthesis of the following compound from the given starting material.